Topic test – Foundation tier

GCSE Mathematics
(Perimeter and Area)

1

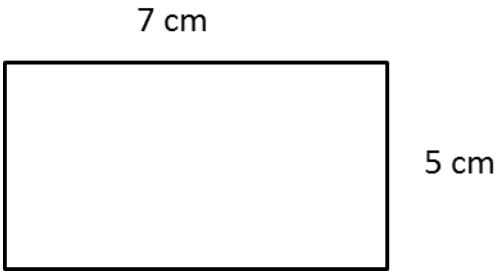

This rectangle is 7 cm long and 5 cm wide.

Not drawn accurately

1 a) Calculate the perimeter of the rectangle.

Answer _____ cm **[1 mark]**

1 b) Calculate the area of the rectangle.

Answer _____ cm^2 **[1 mark]**

AQA Education (AQA) is a registered charity (number 1073334) and a company limited by guarantee registered in England and Wales (number 3644723). Our registered address is AQA, Devas Street, Manchester M15 6EX.

2

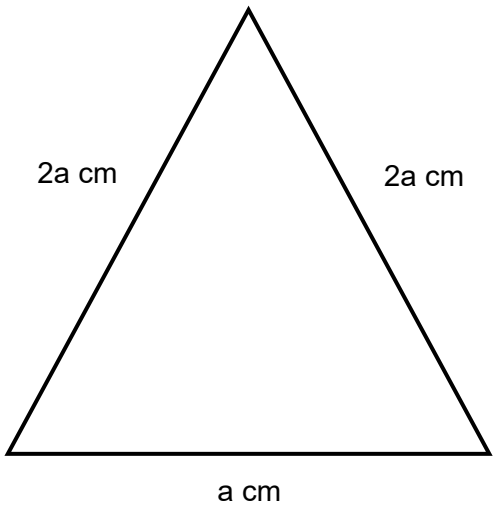

Work out the perimeter of this triangle.

Simplify your answer.

[1 mark]

Answer _____ cm

Find a formula for the area of each of the following shapes

3 a)

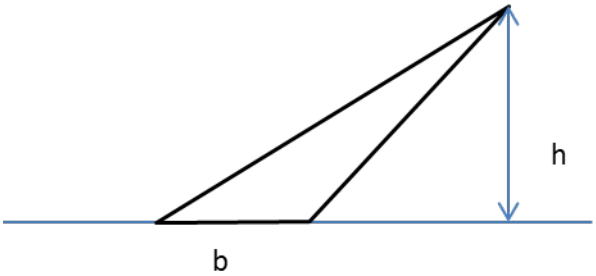

Answer _____ **[1 mark]**

3 b)

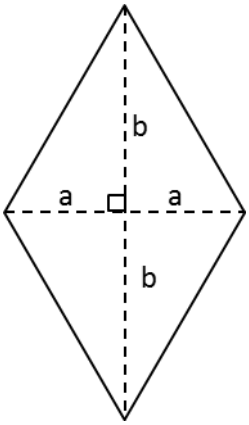

Answer _____

[2 marks]

3 c)

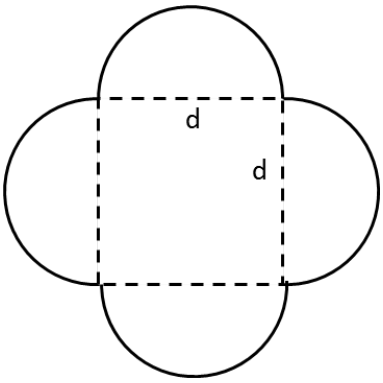

Answer _____

[3 marks]

4)

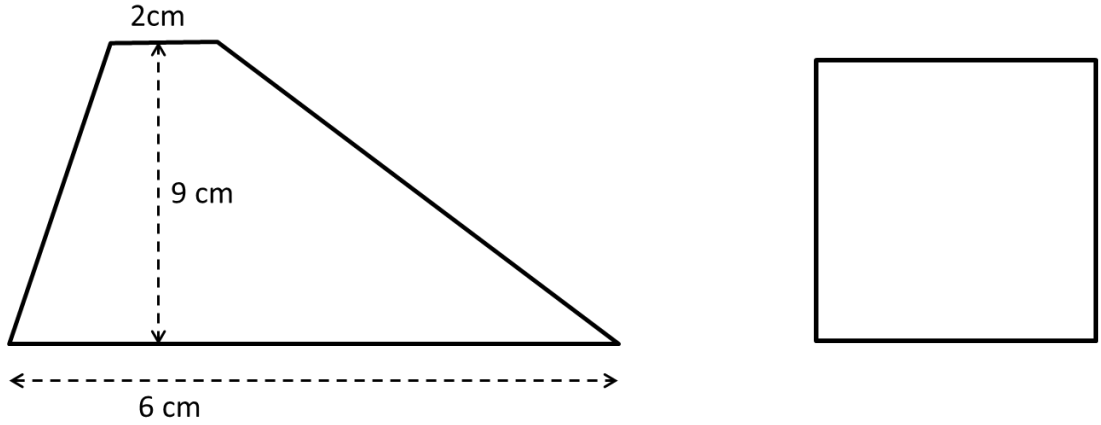

The trapezium and the square have the same areas.

Not drawn accurately

What is the perimeter of the square?

Answer _____ cm **[4 marks]**